Multiply by 3

1 Complete the sentences.

a)

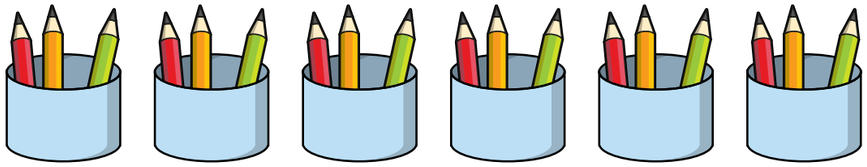

There are ☐ equal groups of ☐

☐ + ☐ + ☐ + ☐ + ☐ + ☐ = ☐

☐ × ☐ = ☐

b)

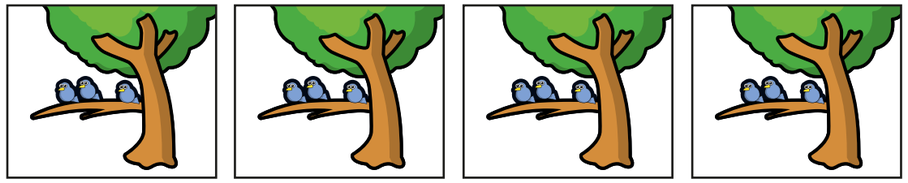

There are ☐ equal groups of ☐

☐ = ☐ + ☐ + ☐ + ☐

☐ = ☐ × ☐

c)

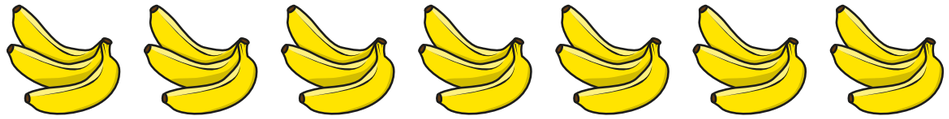

There are ☐ equal groups of ☐

☐ + ☐ + ☐ + ☐ + ☐ + ☐ + ☐ = ☐

☐ × ☐ = ☐

Could you write the number sentences in a different way?

2 Write two multiplication sentences for each part of the question.

a)

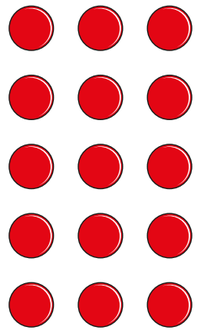

☐ × ☐ = ☐

☐ × ☐ = ☐

© White Rose Maths 2019

b)

3	3	3	3	3	3	3	3	3	3

☐ × ☐ = ☐

☐ × ☐ = ☐

3 Complete the diagram.

Number story	Bar model
6 × 3 = 18	
Addition sentence	Draw it

4

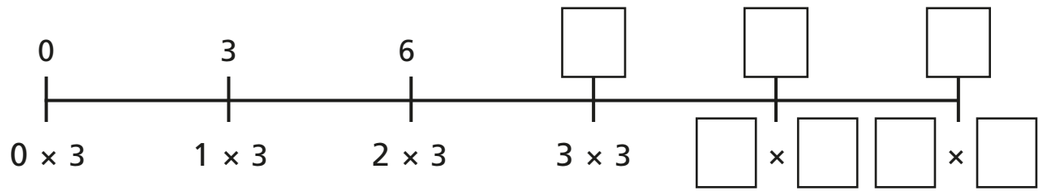

Complete the number line.

5

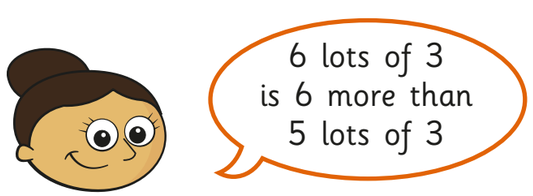

Do you agree with Dora? _____

Explain why.

_____

_____

6

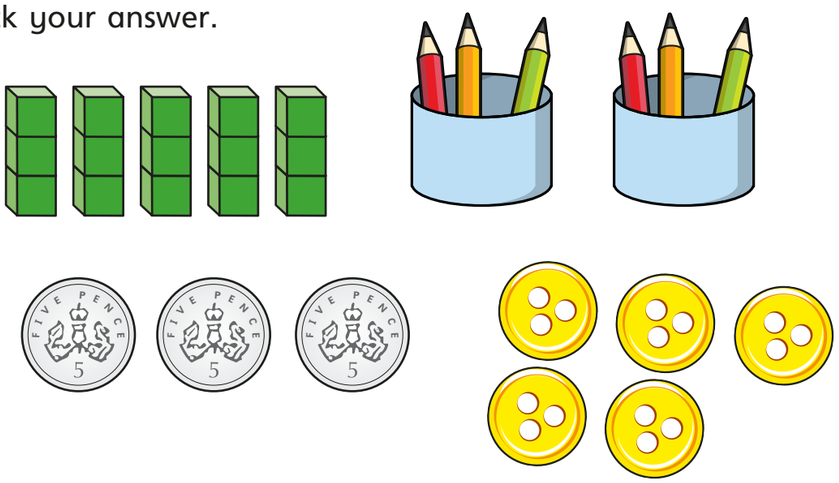

Which is the odd one out?

Tick your answer.

Explain your answer.

_____

_____

Is there more than one answer?

© White Rose Maths 2019